Number Bonds to 5 Adding Machine Activity

Use the adding machine to help you work out the answer to the number sentences.

4 + 1 = ☐

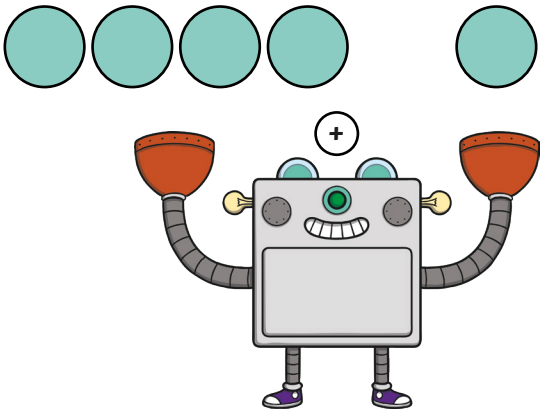

2 + 3 = ☐

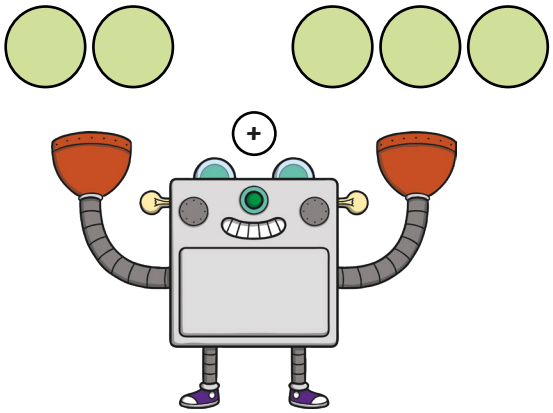

5 + 0 = ☐

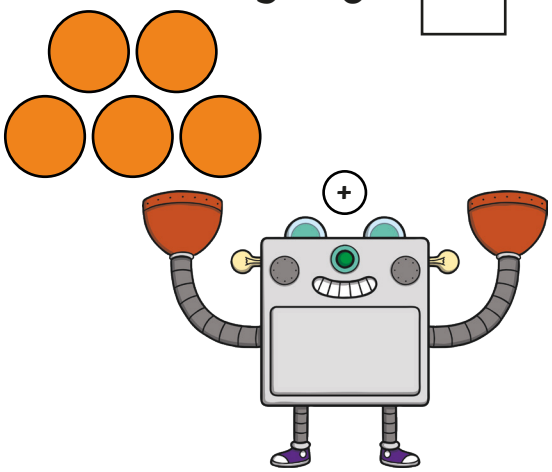

3 + ☐ = 5

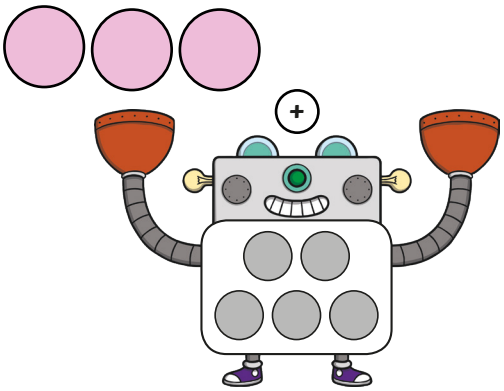

☐ + 5 = 5

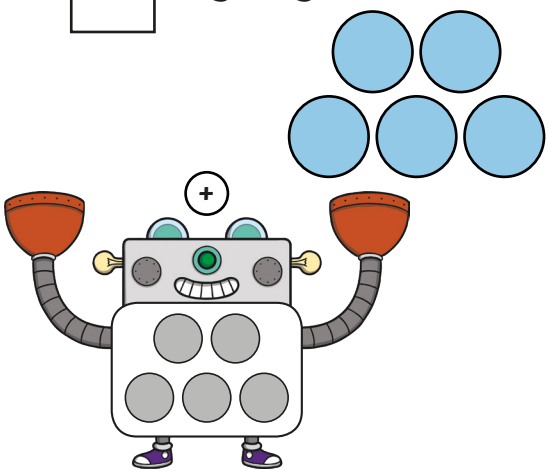

1 + ☐ = 5

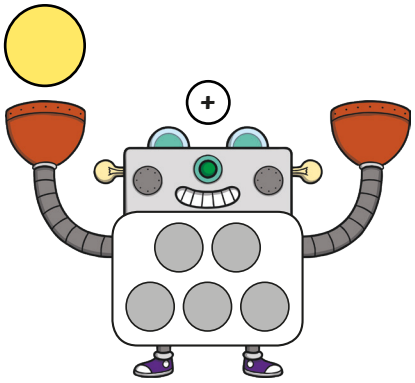

3 + 2 = ☐

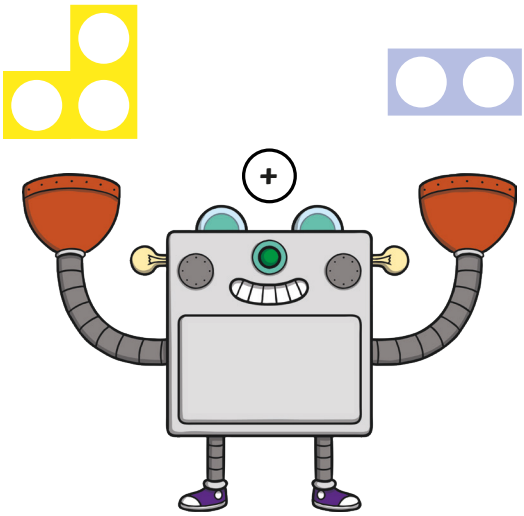

0 + 5 = ☐

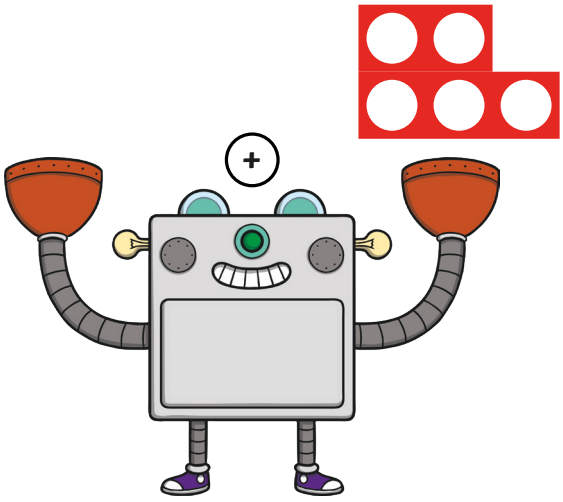

1 + 4 = ☐

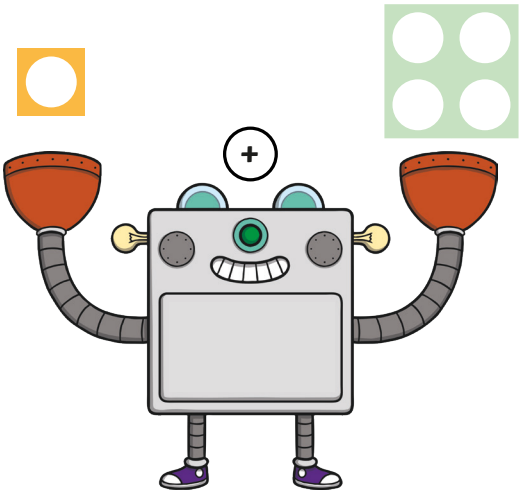

4 + ☐ = 5

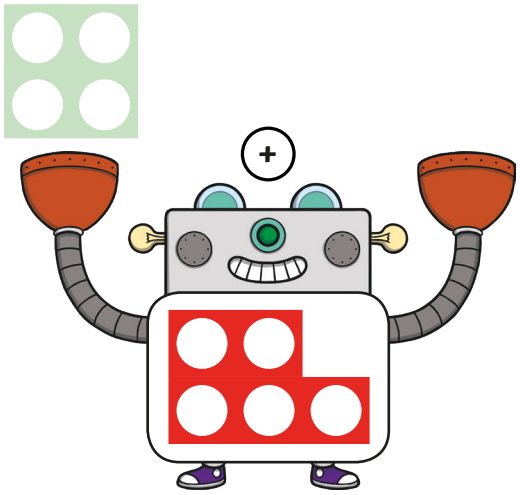

☐ + 0 = 5

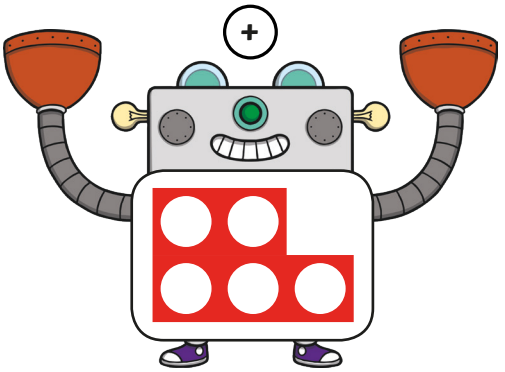

2 + ☐ = 5

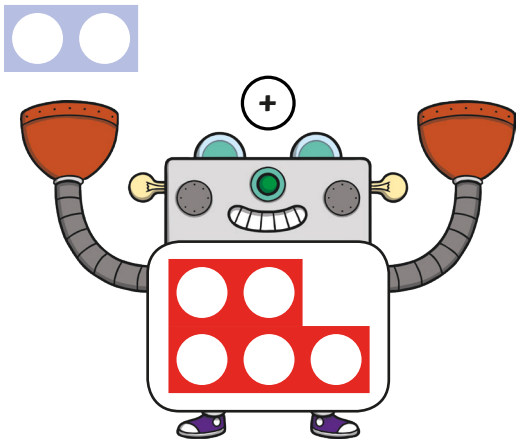